Name: _____ *Date:* _____

Major Scale Notation

MUSIC THEORY WORKSHEET

Write out the following major scales, ascending & descending, one octave. Use whole notes. Remember the accidentals!

C MAJOR

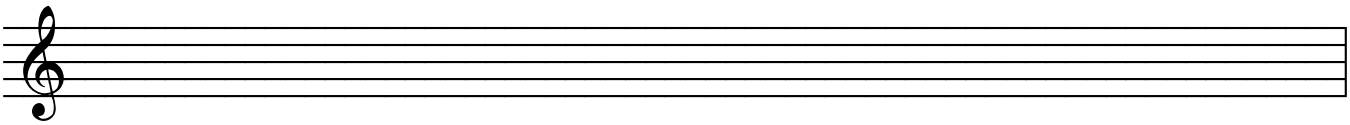

G MAJOR

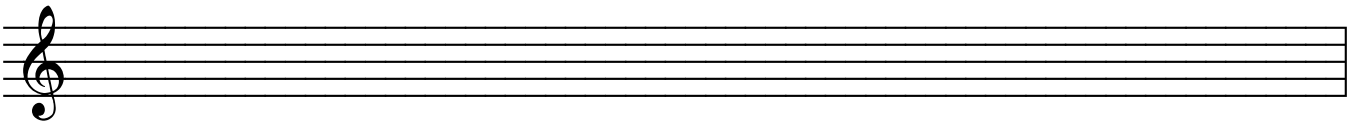

D MAJOR

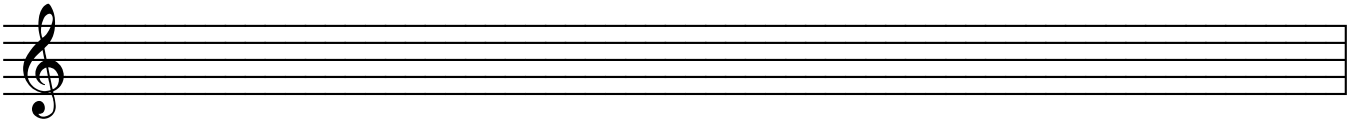

A MAJOR

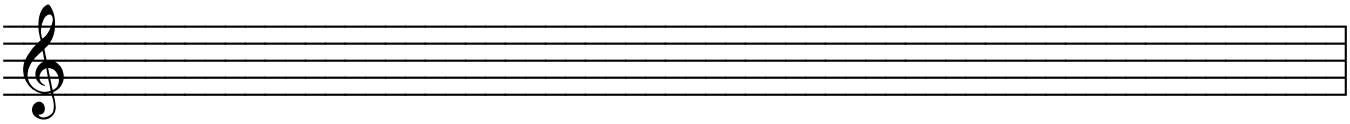

E MAJOR

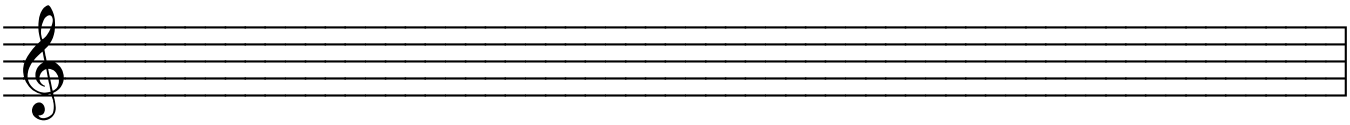

B MAJOR

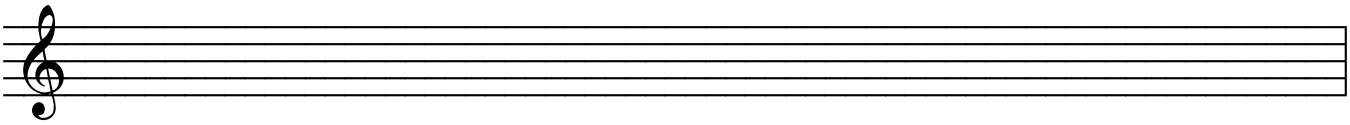

F MAJOR

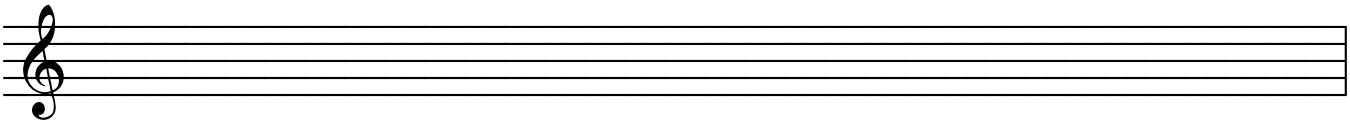

© 2014 Lacie Bowman | Find more theory worksheets at www.sfzMusicBlog.com.